# Important Questions for Class12 History

## Chapter 11

## Map Based Question

**Question 1**

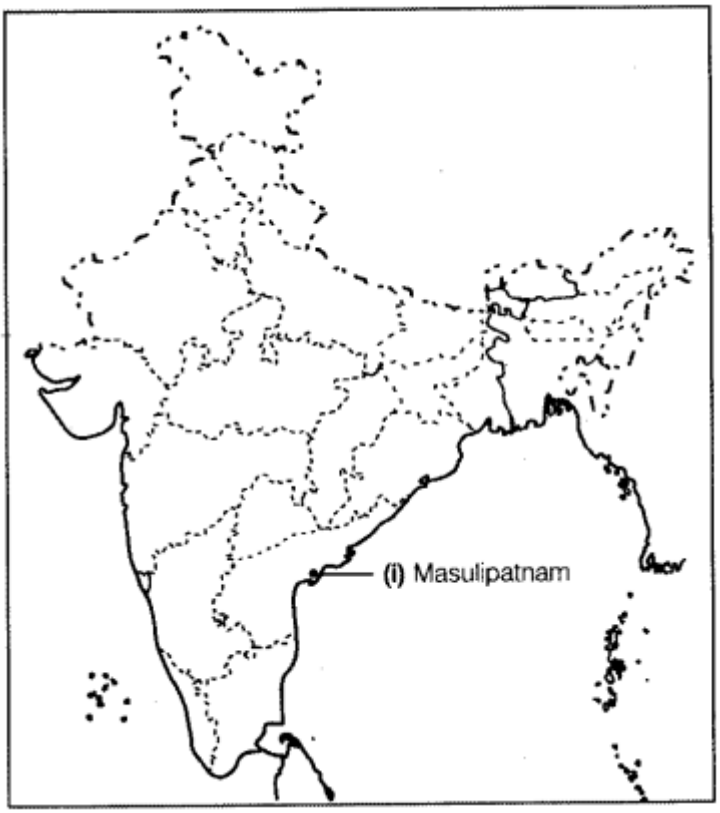

**On the given outline map of India locate and label the following appropriately.**

**(i) Masulipatnam a territory under British control during 1857.**

**2.**

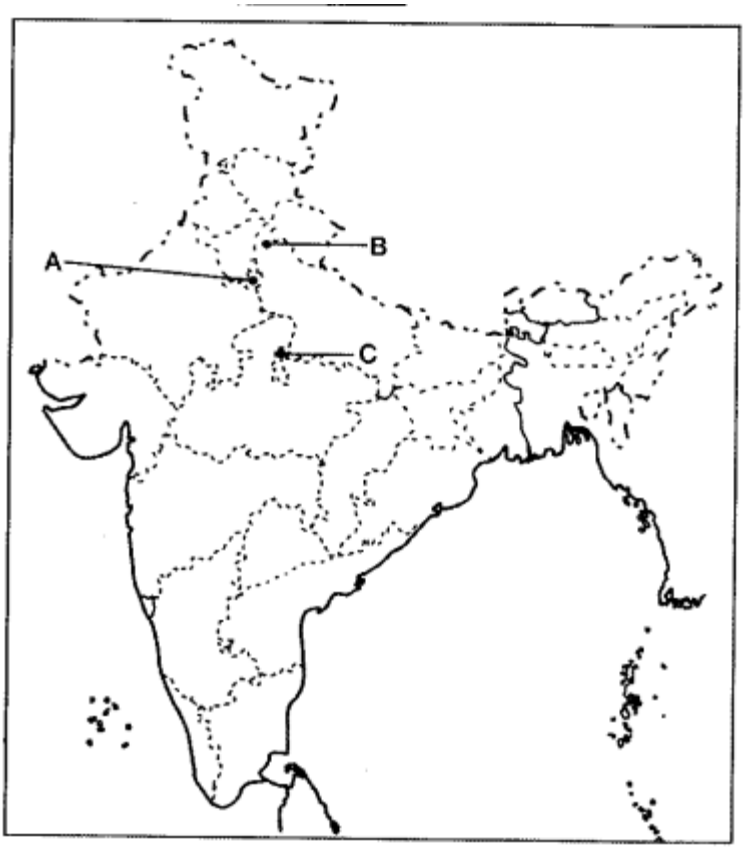

**Question**

**On the map 3 centres of the Revolt of 1857 have been marked as A, B and C.**

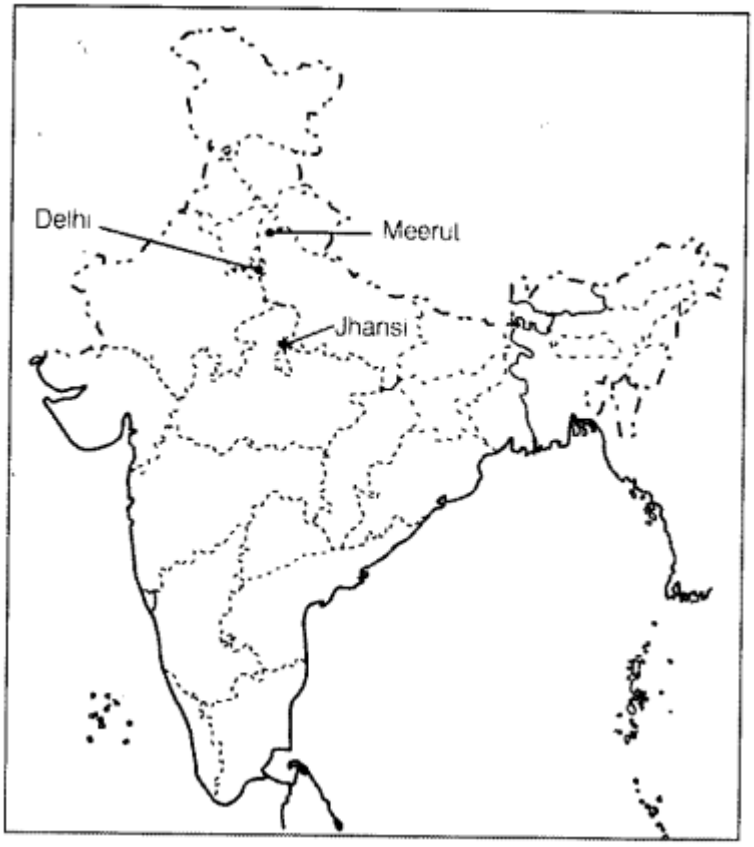

**Answer:**
**A. Delhi**
**B. Meerut**

**C. Jhansi**

**3.**

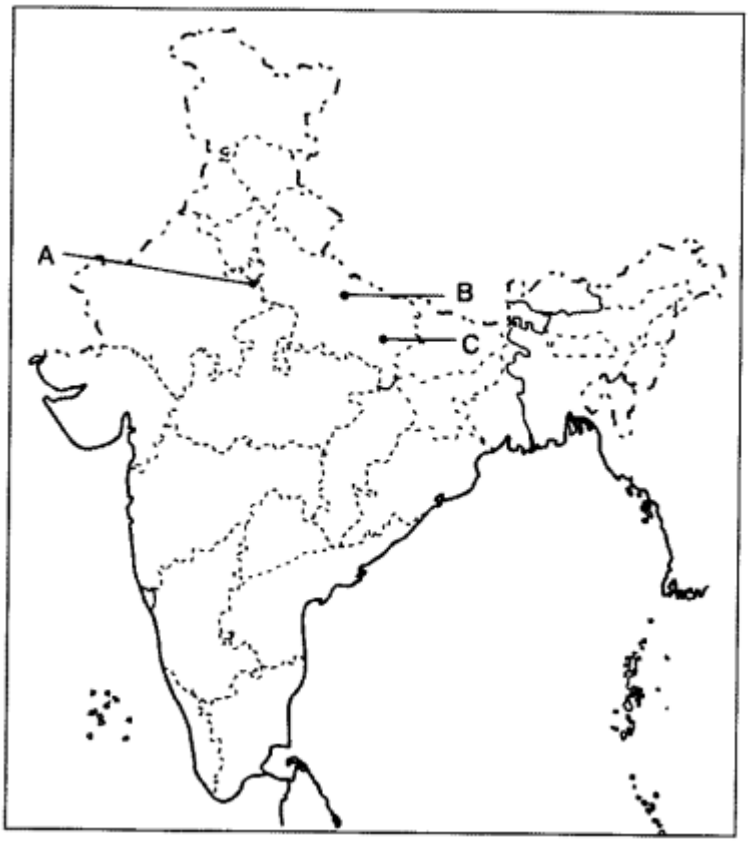

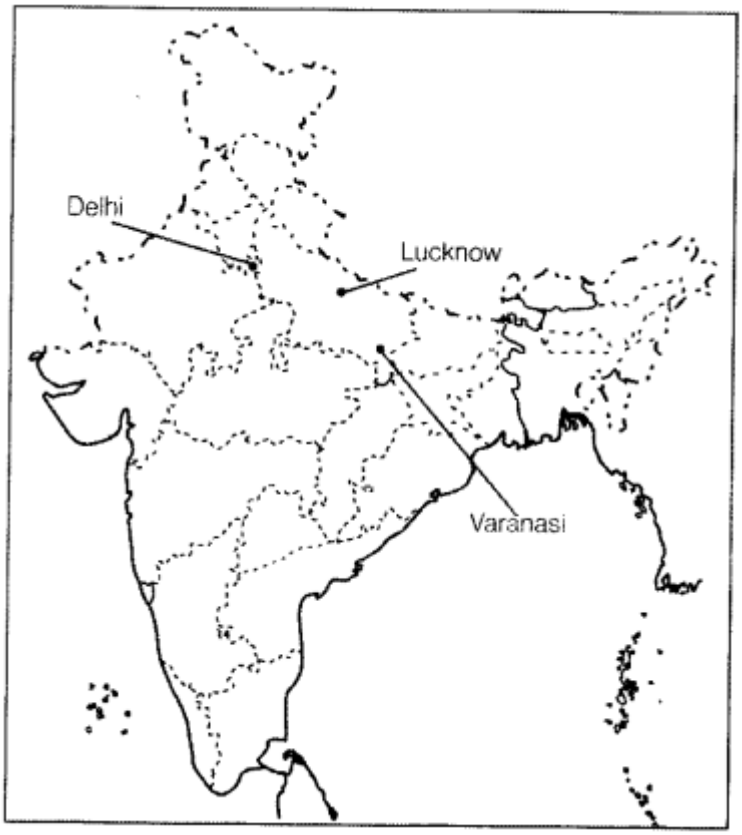

**Question**

**On the same political outline map of India three places related to the centres of the revolt of 1857 have been marked as A, B and C.**

**A. Delhi**
**B. Lucknow**
**C. Varanasi**

**4.**

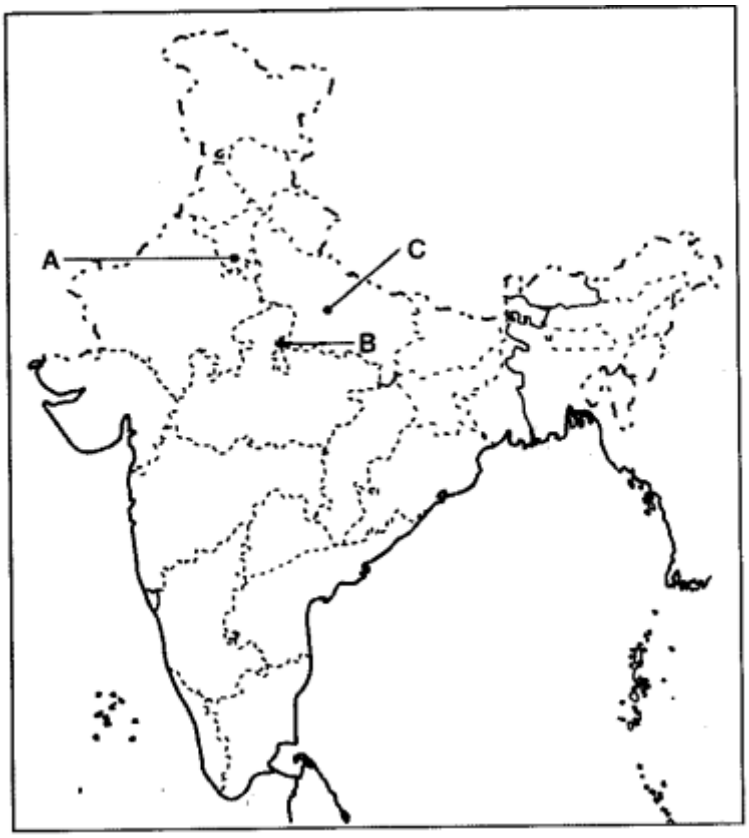

**Question**

**On the map 3 centres of the revolt of 1857 have been marked as A,B and C.**

**Answer:**

**A. Delhi**

**B. Jhansi**

**C. Lucknow**

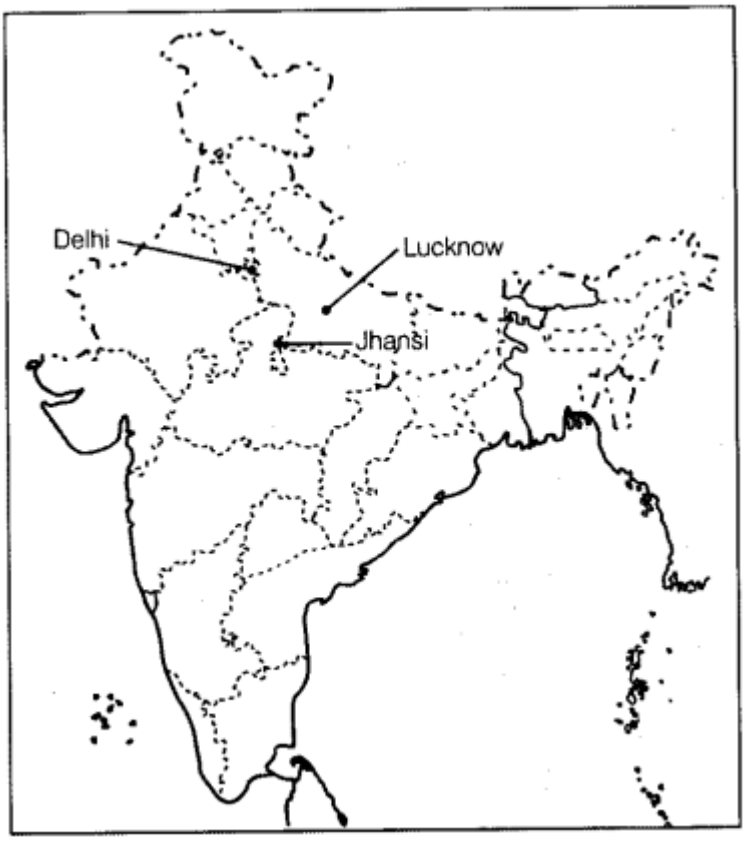


**5.**

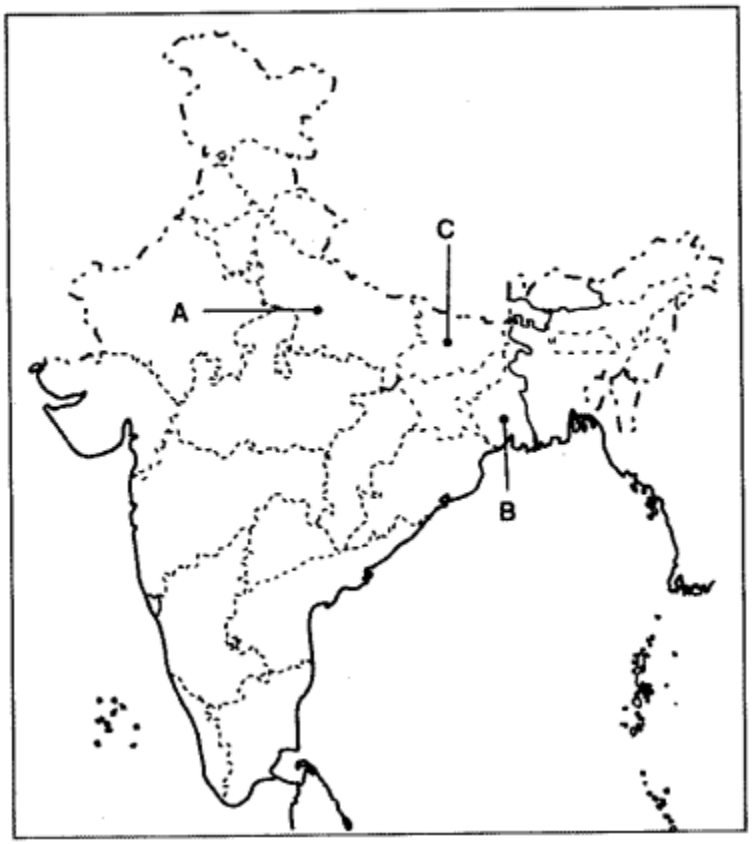

**Question**

**On the map 3 territories/cities under the British control in 1857 have been marked as A, B and C.**

**Answer:**
**A. Lucknow**
**B. Calcutta**

**C. Patna**

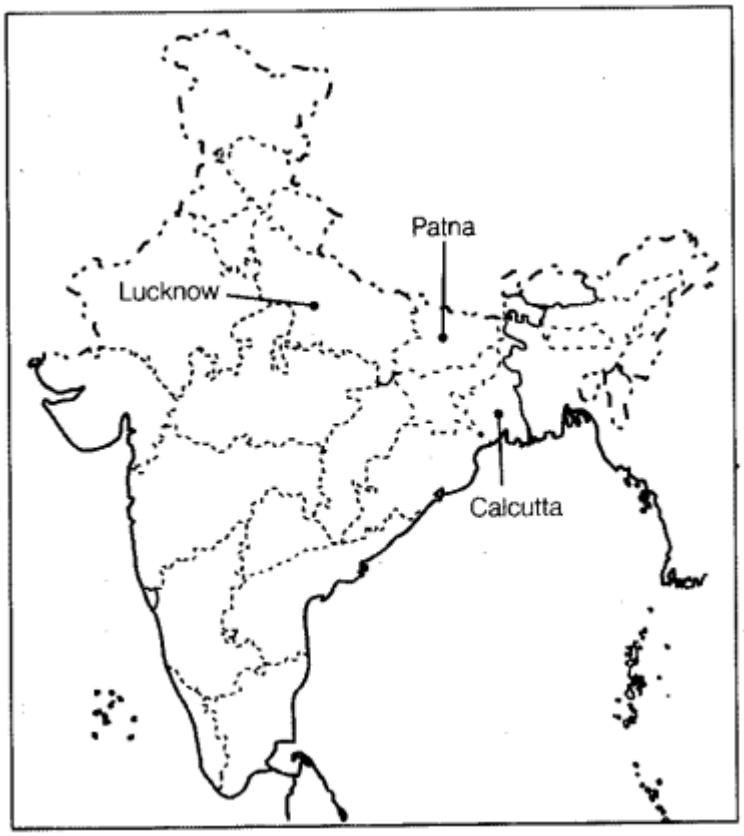


**6.**

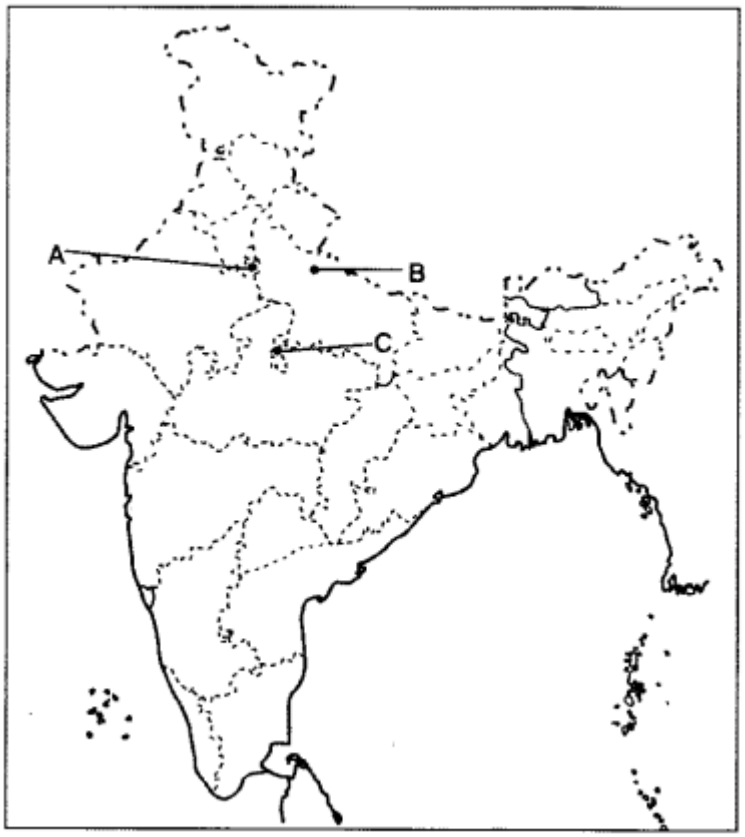

**Question**

**On the map 3 important centres of the revolt of 1857 have been marked as A, B and C.**

**Answer:**
**A. Delhi**
**B. Bareilly**

## C. Jhansi

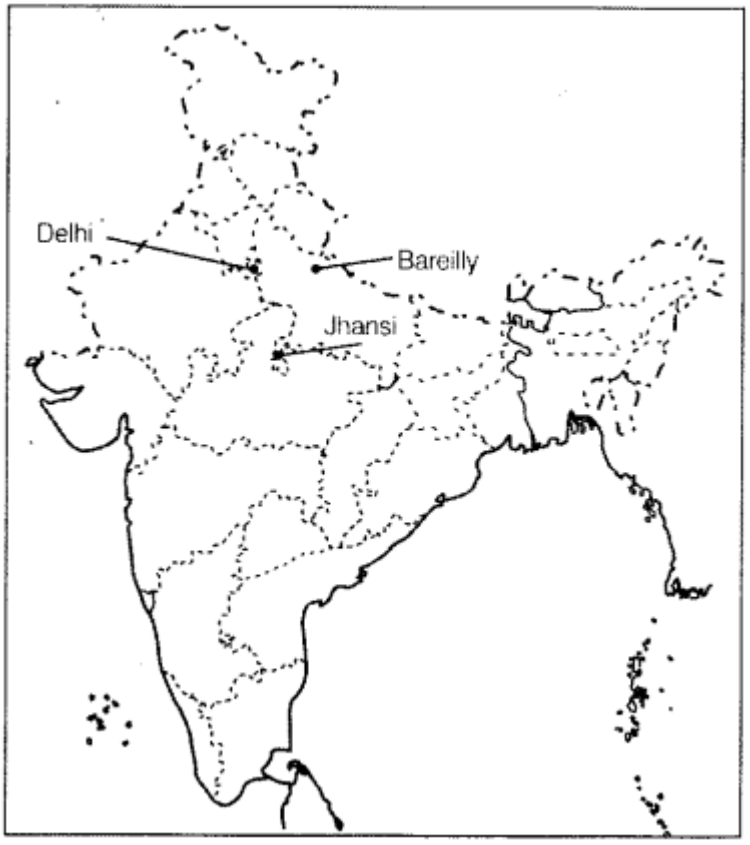